Make Your Own Area

Make a shape using the given area.

Area: $10\ cm^2$

Area: $5\ cm^2$

Area: $8\ cm^2$

Area: $6\ cm^2$

Area: $9\ cm^2$

Area: $3\ cm^2$

Area: $4\ cm^2$

Area: $16\ cm^2$

Area: $7\ cm^2$

Make Your Own Area

Make a shape using the given area.

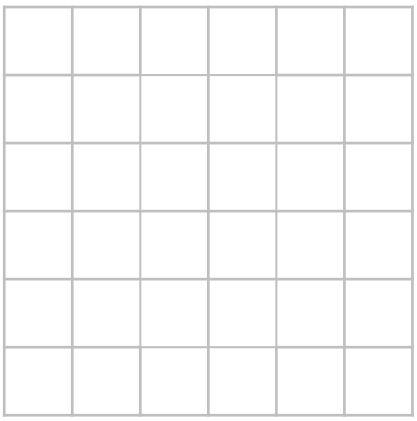

Area: $11\frac{1}{2}\ cm^2$

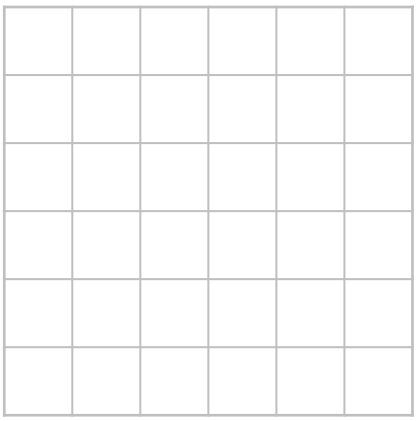

Area: $6\frac{1}{2}\ cm^2$

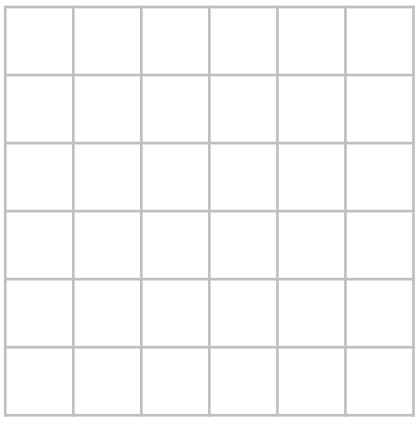

Area: $7\frac{1}{2}\ cm^2$

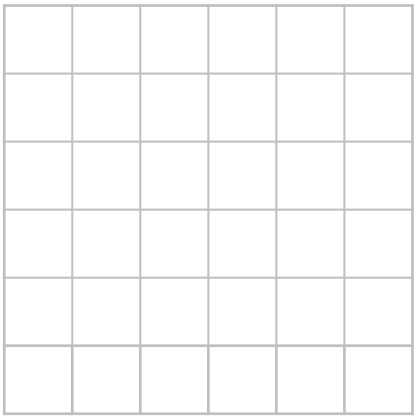

Area: $4\frac{1}{2}\ cm^2$

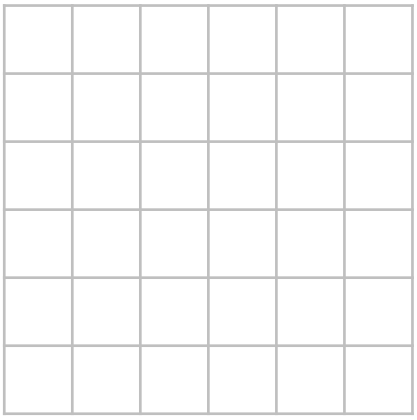

Area: $13\frac{1}{2}\ cm^2$

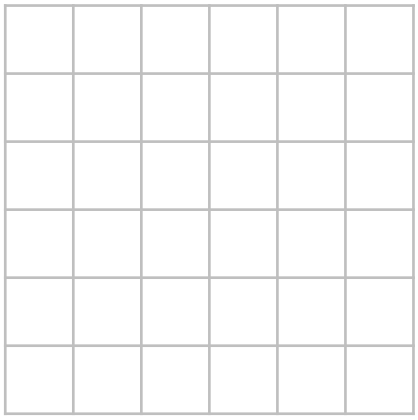

Area: $8\frac{1}{2}\ cm^2$

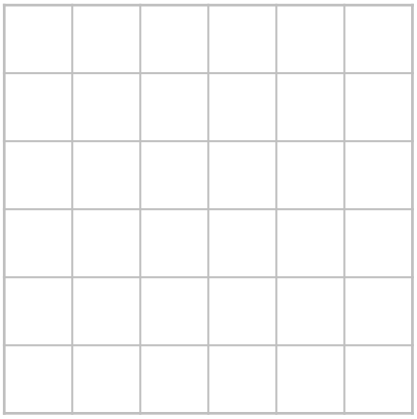

Area: $2\frac{1}{2}\ cm^2$

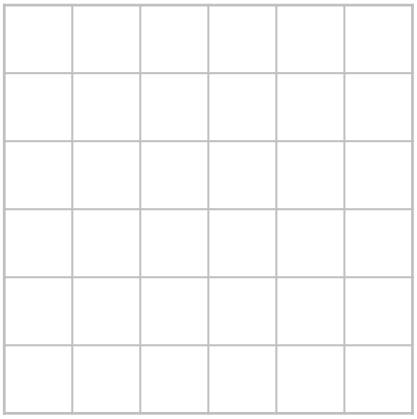

Area: $9\frac{1}{2}\ cm^2$

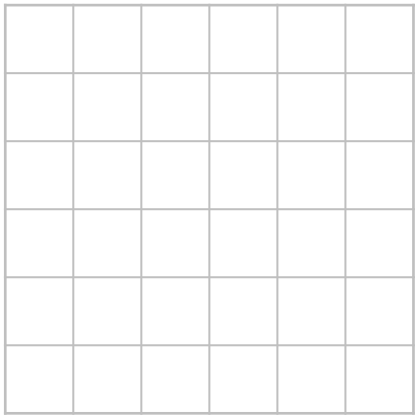

Area: $15\frac{1}{2}\ cm^2$