Fractions to Decimals - Tenths

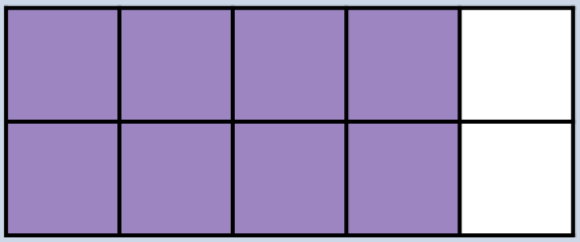

All the rectangles below have been divided into 10 equal parts. Each part is $\frac{1}{10}$ which can also be written as a decimal: 0.1 Fill in the fraction and the decimal or shade the square to match the given fraction.

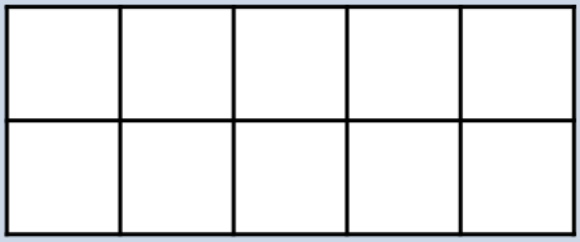

Fraction $\frac{8}{10}$

Decimal 0.8

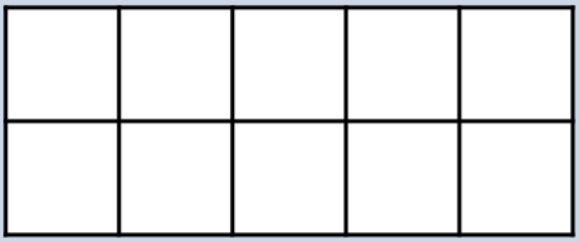

Fraction $\frac{1}{10}$

Decimal 0.1

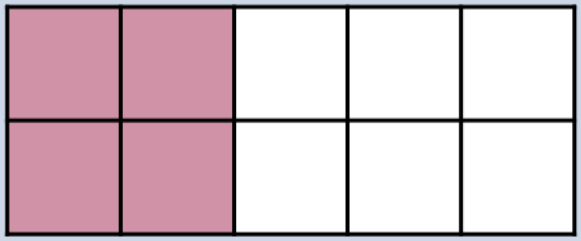

Fraction $\frac{2}{10}$

Decimal 0.2

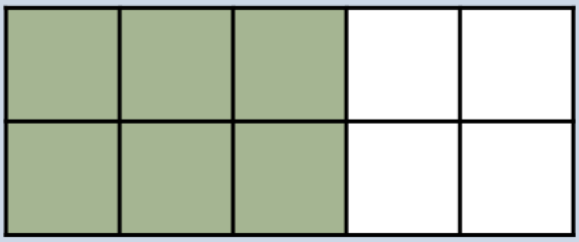

Fraction ____

Decimal

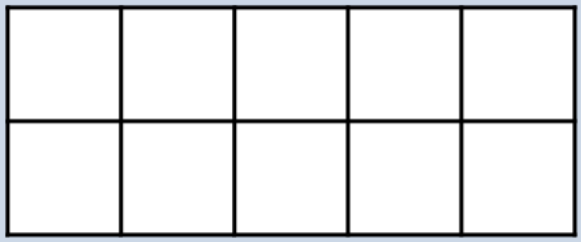

Fraction ____

Decimal

Fraction $\frac{6}{10}$

Decimal

Fractions to Decimals - Tenths

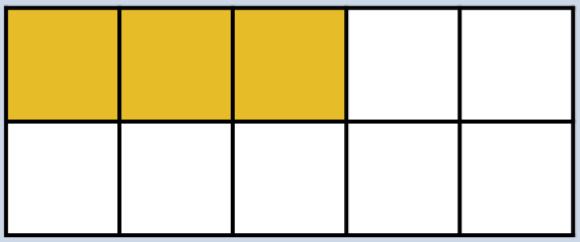

All the rectangles below have been divided into 10 equal parts. Each part is $\frac{1}{10}$ which can also be written as a decimal: 0.1 Fill in the fraction and the decimal or shade the square to match the given fraction.

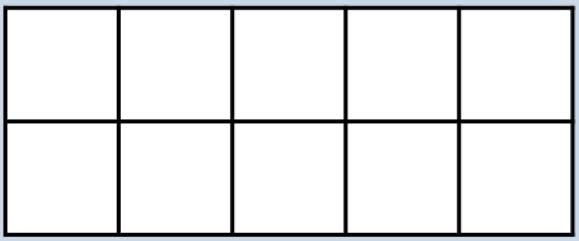

Fraction ____

Decimal

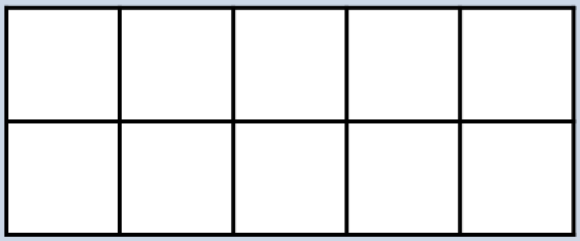

Fraction $\frac{4}{10}$

Decimal

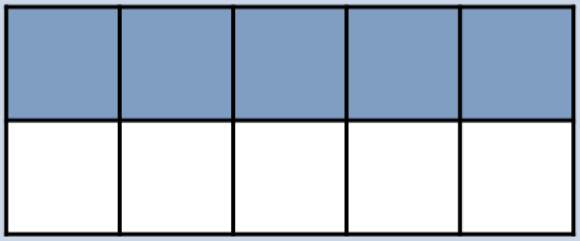

Fraction $\frac{8}{10}$

Decimal 0.8

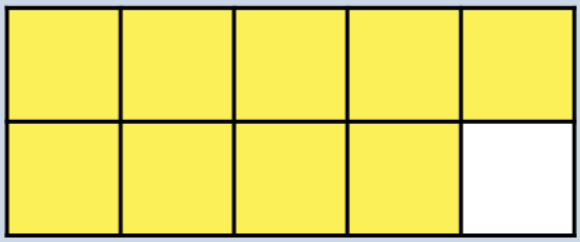

Fraction ____

Decimal

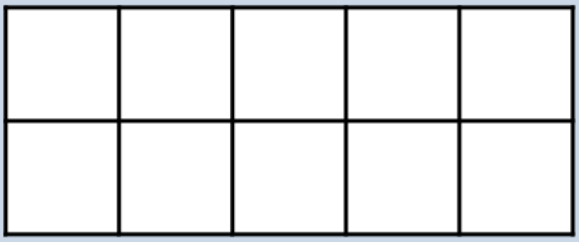

Fraction ____

Decimal

Fraction $\frac{10}{10}$

Decimal